Activity Sheet: Draw a Diagram

Name: _____

1)

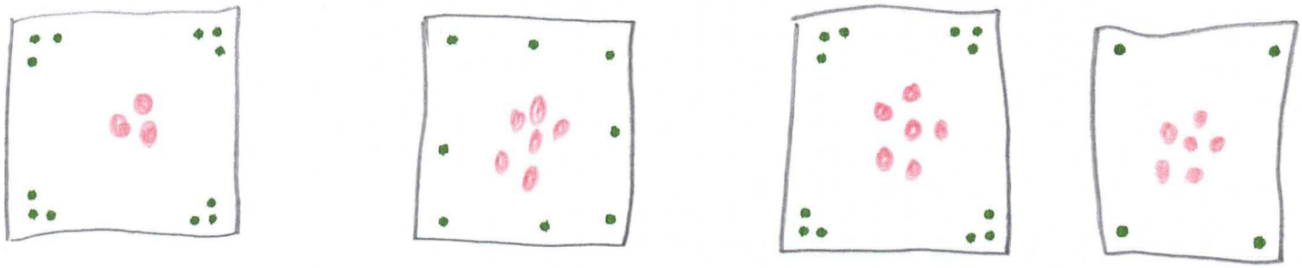

Which diagram shows Sarah's cake?

2) Show the Scene:
How many roses are there in the row?

3) Show the Story:
What level is Patrick on?

4)

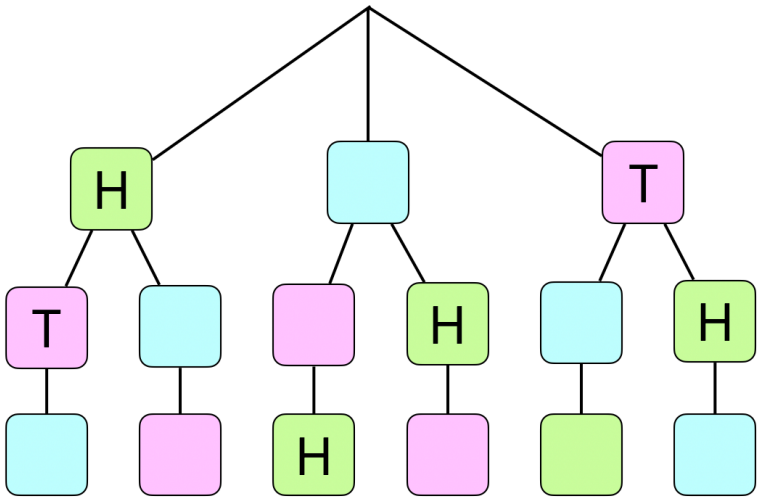

Complete the Tree Diagram:

Copyright © 2024 Australasian Problem Solving Mathematical Olympiads (APSMO) Inc. and Mathematical Olympiads for Elementary and Middle Schools. All rights reserved.

Activity Sheet: Draw a Diagram

ANSWERS

1)

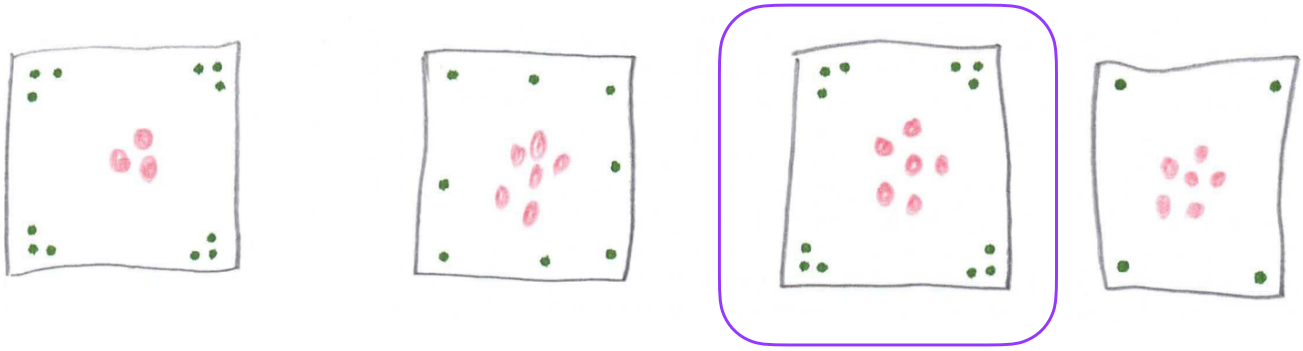

Which diagram shows Sarah's cake?

2) Show the Scene:
How many roses are there in the row? **18**

3) Show the Story:
What level is Patrick on? **Level 2**

4)

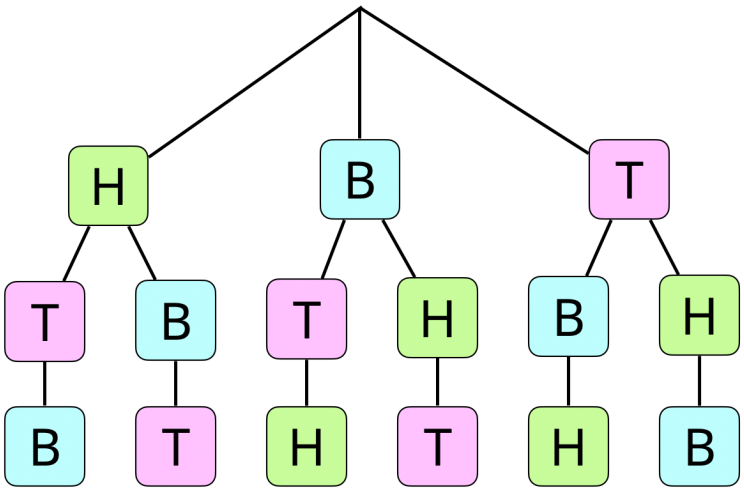

Complete the Tree Diagram:

Copyright © 2024 Australasian Problem Solving Mathematical Olympiads (APSMO) Inc. and Mathematical Olympiads for Elementary and Middle Schools. All rights reserved.